Geometria

Inserisci i dati nello schizzo e costruisci la figura.

D

1.

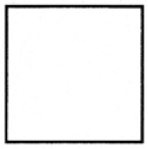

Quadrato
   Diagonale d = 5 cm

2.

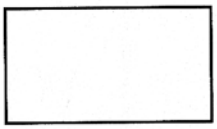

Rettangolo
   Diagonale d = 8 cm
   lunghezza l = 7 cm

A

3.

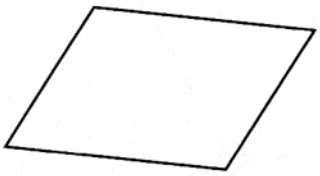

Parallelogramma
   lato a = 5 cm
   lato b = 3.5 cm
   (altezza h_a = 3 cm)

A B

4.

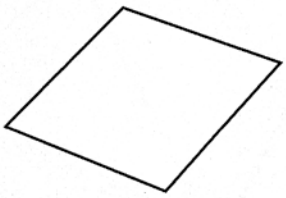

Rombo
   lato a = 4.5 cm
   (altezza h_a = 4 cm)

A B